Organelles in Eukaryotic Cells

What are the functions of different organelles in a cell?

Why?

The cell is the basic unit and building block of all living things. Organisms rely on their cells to perform all necessary functions of life. Certain functions are carried out within different structures of the cell. These structures are called **organelles**.

Model 1 – How Is a Cell Like a Factory?

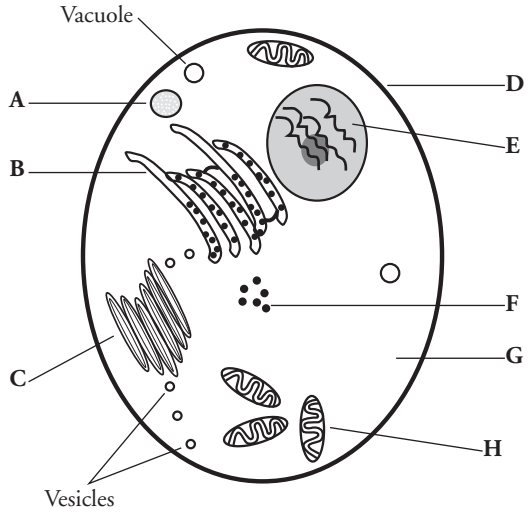

Part of factory	Cell organelle	Function
Control room (E)	Nucleus	Contains and protects genetic material (DNA)
Factory manager	DNA/chromo-somes	Information for making proteins
Assembly workers (F)	Ribosomes	Make proteins
Production line (B)	Endoplasmic reticulum (ER)	Transports and finishes proteins and other biologi-cal molecules
Custodians (A)	Lysosomes	
Power generators (H)	Mitochondria	
Shipping department (C)	Golgi apparatus	
Factory interior (G)	Cytoplasm	Space for work to be done
Items to be shipped	Vesicles	Cellular pack-age containing products such as protein
Warehouse for storage of products	Vacuole	
Loading dock	Pores/gated channels	Points of entry and exit for materials
Security fence (D)	Cell membrane	

1. Using the letters from the table in Model 1, label the cell diagram with the organelle names.
2. According to the table,
   a. what substance is analogous to a factory manager?

   b. in what organelle would this substance be found?

3. Using the information in Question 2, which cell organelle controls the activities of the entire cell?

4. Which organelle generates energy to power cellular activities?

5. Which organelle is responsible for assembling proteins?

6. Once proteins have been assembled, to which organelle would they go next?

7. Into what organelle might the cellular products be placed?

8. Fill in the missing functions of cellular organelles in the table in Model 1.

STOP

9. Starting with instructions from the factory manager (DNA/chromosomes), create a flow chart to show how a protein is produced and shipped from a cell.

STOP

Model 2 – Animal Cells with Organelle(s) Removed

Cell 1

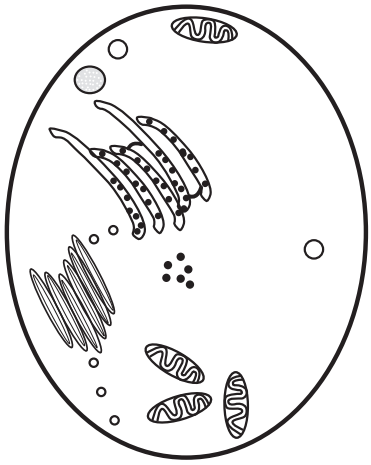

Cell 2

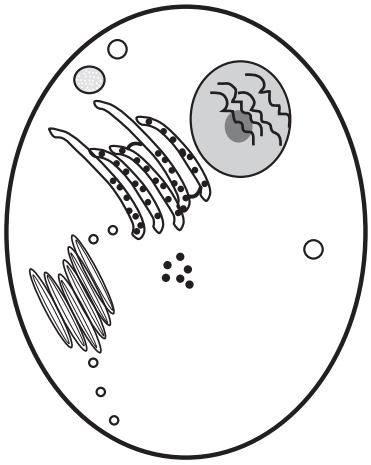

Cell 3

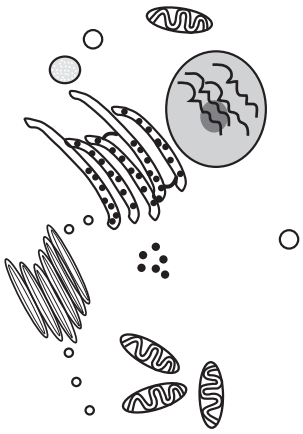

Cell 4

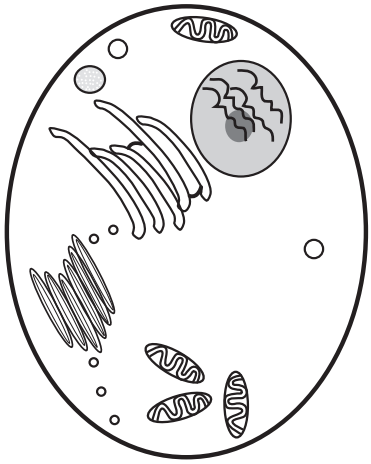

Cell 5

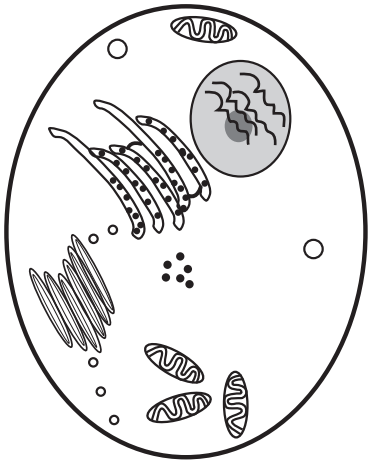

Cell 6

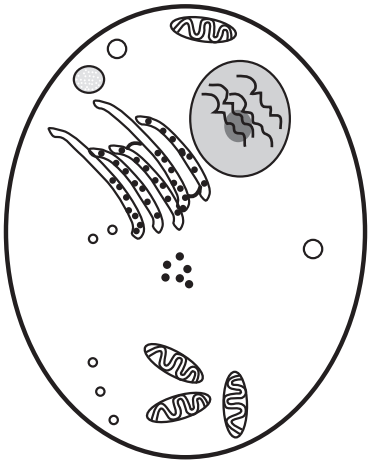

Cell 7

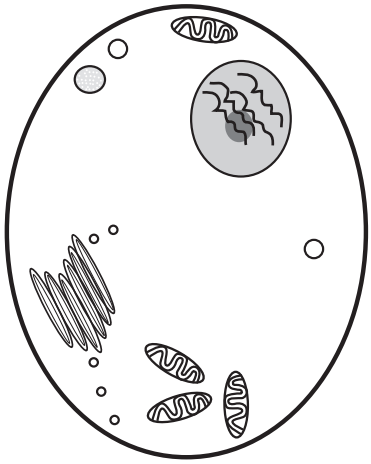

Cell 8

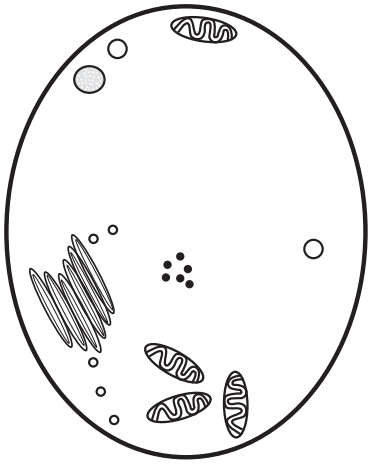

Cell 9

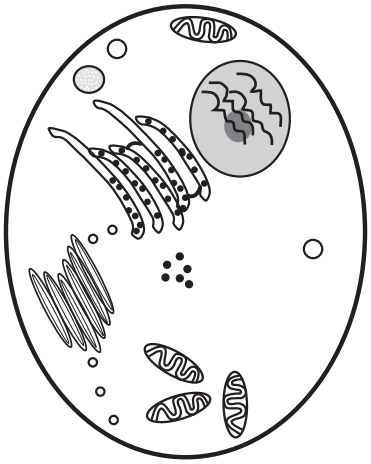

10. Study the cells in Model 2. Which cell is not missing any organelles compared to Model 1?

11. Look carefully at Cell 2 in Model 2. Compared to Model 1, what kind of organelle is missing?

12. Using grammatically correct sentences, describe why Cell 2 would not function normally.

13. Which two cells in Model 2 will have difficulty containing and getting rid of wastes within the cell? Why?

14. Cell 1 is missing one organelle. List as many reasons as possible why Cell 1 will not survive.

15. Cell 4 and Cell 7 will not be able to synthesize a major biological molecule. What molecule is this?

Model 3 – Animal Cell vs. Plant Cell

Animal Cell	Plant Cell
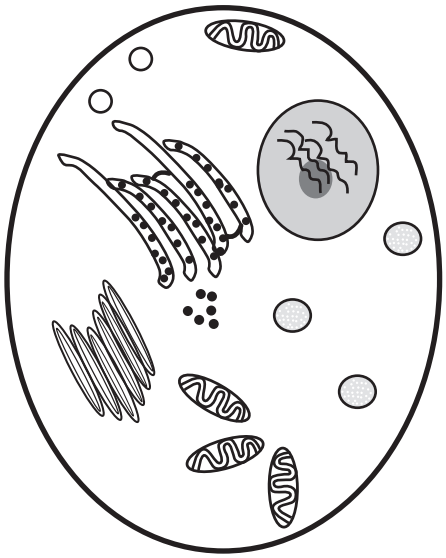	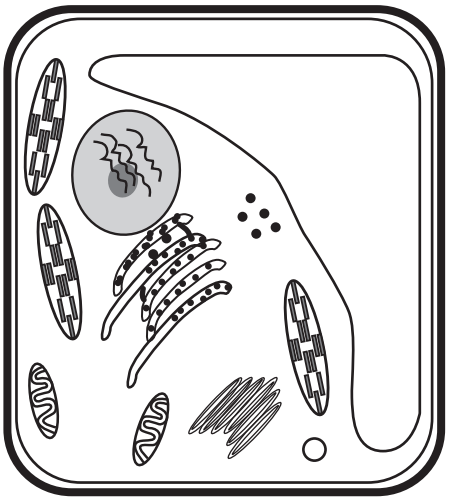

16. Do both cells in Model 3 have a nucleus?

17. Do both cells in Model 3 have mitochondria?

18. Describe at least three differences between the animal and plant cells shown in Model 3.

Read This!

Plant cells have three organelles not found in animal cells. They include the cell wall, large central vacuole, and plastids (including chloroplasts).

19. Complete the table below using the three plant organelles mentioned in the *Read This!* box.

Organelle	Function
	Fluid-filled organelle stores water, enzymes, and waste products. Size of this organelle can change.
	Supports and protects the cell.
	Some store food or pigments; some convert light energy to chemical energy in the form of organic compounds.

20. Label each of these three organelles on the plant cell diagram in Model 3.

STOP

21. Individually, in one grammatically correct sentence, describe why it is necessary for plants to have chloroplasts.

22. As a group, reach a consensus on the answer to Question 21. Record the answer below.

23. The central vacuole stores water. What would happen to the size of the central vacuole if a plant does not have enough water?

24. Describe the appearance of the vacuole in a well-watered plant. What effect would this have on the cell wall of the plant?

25. Using your response to Question 24, construct an explanation for why a plant has both a rigid cell wall and a cellular membrane.

Extension Questions

Read This!

All cells undergo cellular respiration for the production of energy. Energy is necessary for all metabolic activity within the cell.

The formula for cellular respiration is

$$C_6H_{12}O_6 + 6O_2 \longrightarrow 6CO_2 + 6H_2O + \text{energy/ATP}$$

Plants carry out photosynthesis for the production of glucose. The glucose then becomes the energy source for cellular respiration.

The formula for photosynthesis is

$$6CO_2 + 6H_2O \xrightarrow{\text{Sun's energy}} C_6H_{12}O_6 + 6O_2$$

26. Study the information given in the *Read This!* box.
    a. In what organelle does cellular respiration occur?

    b. Do plant and animal cells both have this structure?

27. In what organelle does photosynthesis occur? Do plant and animal cells both have this structure?

28. Using the equations above, explain the relationship between mitochondria and chloroplasts.

29. Plants have both mitochondria and chloroplasts; they can produce their own glucose to fuel cellular respiration. Animal cells, on the other hand, have only mitochondria. If an animal eats only meat what would be its source of glucose?

30. Where in the human body would you find cells with a large number of mitochondria? Why?